K.C.S.E YEAR 2010 PAPER 2

SECTION A (30 marks)

Answer all the questions in this section in the spaces provided

1 Name the causal agent of anaplasmosis disease in cattle, *(1/2* mark)

2 List four materials that can be used in constructing a Kenya Top Bar Hive. (2 marks)

3 (a) Name two breeds of dairy cattle that originated from the Channel Islands. (1 mark)

(b) Give the distinguishing colour for each of the following breeds of livestock:

(i) chinchilla rabbit; ($^1/_2$ mark)

(ii) toggenburg goat. (1/2mark)

4 State four reasons for castration in pig production. (2 marks)

5 State **four** characteristics of roughage livestock feeds. (2 marks)

6 State two functions of the crop in poultry digestive system. (I mark)

7 State **four** roles of worker bees in a colony. *(2* marks)

8 Give **four** reasons for controlling livestock diseases. (2 marks)

9 State **two** control measures for fowl pox disease in poultry.

10 State **one** function for each of the following:

(a) shovel; *(¥2.* mark)

(b) strip cup. (11/2mark)

11 Give **three** reasons for carrying out maintenance practices on a mower (11/2 marks)

12 Give **three** limitations of using solar power on the farm. *(1/2* marks)

13 Why is it important to have a thermostat on a cooling system of a tractor engine? (1 mark)

14 Give two advantages of using a disc plough over a mouldboard plough in primary cultivation. (1 mark)

15 Name **four** tools that are used when laying concrete blocks during construction of a wall.(2 marks)

16 Why is it necessary to have guard rails in a farrowing pen? (1 mark)

17 Give **two** reasons for having a footbath in a cattle dip. (1 mark)

18 Distinguish between the following practices as used in livestock production;

(a) crutching and ringing in sheep management; (2 marks)

(b) cropping and harvesting in fish farming. (2 marks)

19 Give three ways in which infectious diseases can spread from one livestock to another within a farm. (1 *Vi* marks)

SECTION B (20 marks)

Answer all the questions in this section in the spaces provided,

20 The following illustrations show the behaviour of chicks in a brooder. Study them carefully and answer the questions that follow.

A

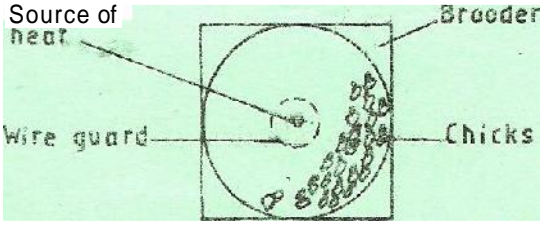

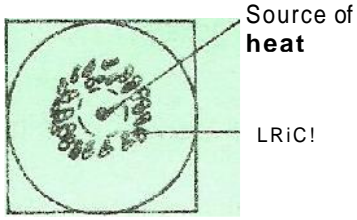

C

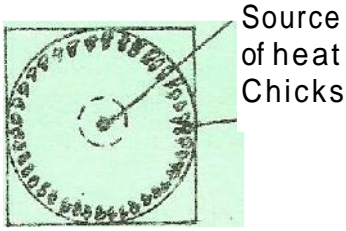

(a) Explain the cause of behaviour observed in chiefs for each of the illustrations labeled A, B and C. (3 marks)

(b) Give a reason for making the brooder wail round in shape. (1 mark)

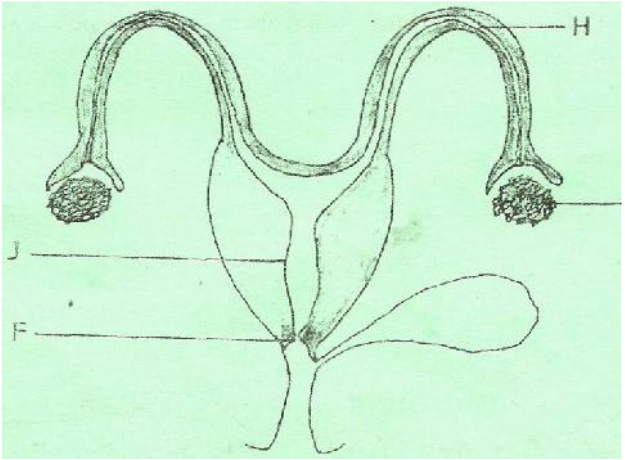

21 The diagram below shows the reproductive system of a cow. Study it carefully and answer the questions that follow.

(a) Name the parts labelled F and H,

(b) Give **two** functions of the part labelled G (2 marks).

(c) **Give** the role of the part labelled J. (2 marks)

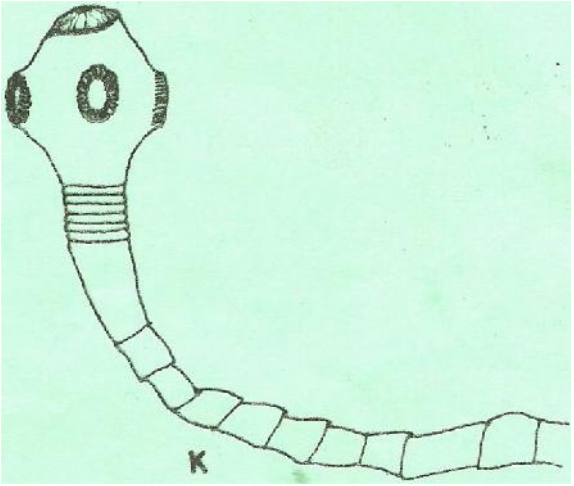

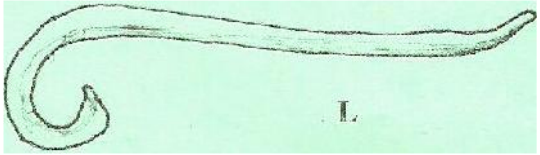

Below are diagrams of internal parasites. Study them carefully and answer the questions that follow.

(a) Identify the parasites labelled K and L.

(b) Name the developmental stage of the parasite labelled K in cattle muscles. (1/2 mark)

(c) Outline the procedure of handling a heifer when administering a liquid deworming drug to control the parasites illustrated above. (2 1/2marks)

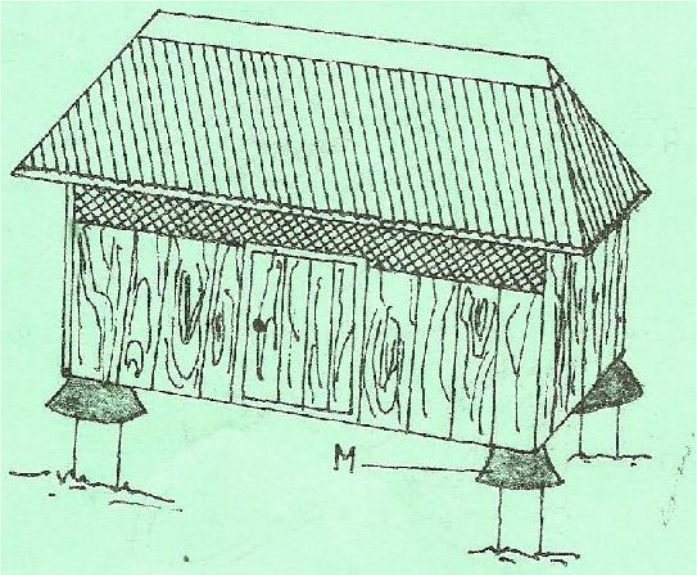

23 Below is a diagram of a farm structure for storing grains. Study it carefully and answer the questions that follow.

(a) Identify the farm structure illustrated above.

(b) State the function of the part labelled M. *(1/2* mark)

(c) State two maintenance practices that should be carried out on the farm structure illustrated above in readiness for grain storage. (1 mark)

23.

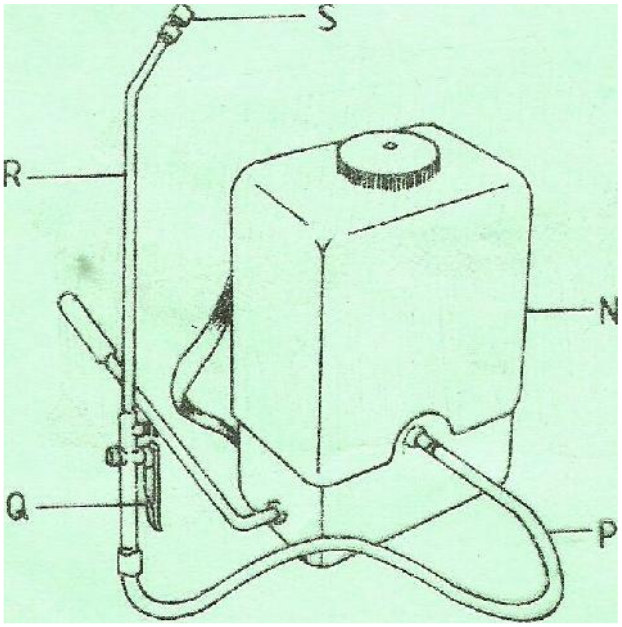

Below is a diagram of a knapsack sprayer. Study it carefully and answer the questions that follow.

(a) Name the parts labelled N, P, Q and R.(2 marks)
(b) State one function of the part labelled S(1 mark)

25.

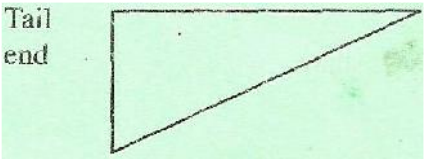

The diagram below illustrates the general shape of a cattle breed. Study it carefully and answer the questions that follow.

Head

(a) Identify the type of breed illustrated by the above shape (1/2 mark)
(b) Give an example of a breed in (a) above. (1/2 mark)
(c) State four physical characteristics of the type of breed identified in (a) above.(2 marks)

SECTION C (40 marks)

*Answer any **two** questions from this section in the spaces provided after question 28.*

26 (a) Outline **five** advantages of artificial insemination in cattle management. (5 marks)
(b) Describe **ten** signs of trypanosomiasis (Nagana) disease in livestock. (10 marks)
(c) Explain **five** functions of water in nutrition. (5 marks)

27 (a) State the function of any **six** parts of a zero grazing unit in dairy farming. (6 marks)
(b) Explain how the power transmitted from a tractor engine is made available for use on the farm under the following subheadings:
(i) propeller shaft; (2 marks)
(ii) power take off (P.T.O) shaft; (2 marks)
(iii) hydraulic system. (2 marks)

(c) Explain **eight** ways in which ticks can be controlled on a livestock farm. (8 marks)

28 (a) Describe **ten** physical characteristics a poultry farmer would use to identify poor layers from a flock of hens. (10 marks)

(b) (i) Outline **three** characteristics of clean milk. (3 marks)

(ii) Explain **seven** factors that affect milk composition in dairy fanning. (7 marks)