For More Free KCSE past papers visit www.freekcsepastpapers.com

K.C.S.E PAST PAPERS

BIOLOGY PAPER 1 2012

1. How does nutrition as a characteristic of living organisms differ in plants and animals?
   (2marks)

2.

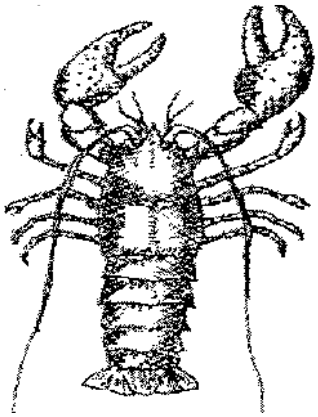

The diagram below represents a certain organism collected by a student at the sea shore.

   (a) Name the class to which the organism belongs.
   (b) Give three reasons for your answer in (a) above.

3.

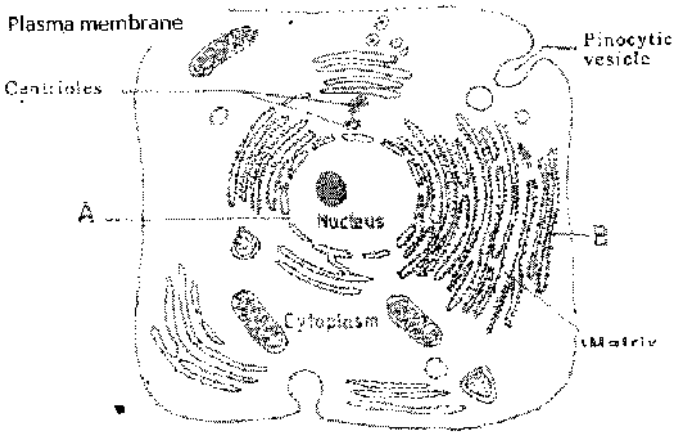

The figure below is a fine structure of a generalised animal cell as seen under an electron microscope.

(a) Name the parts labelled A and B. (2mks)

A.....
B .....

(b) How is the structure labelled B adapted to its function? (2mks)

4. In an investigation, a student extracted three pieces of paw paw cylinders using a
cut back to 50 mm length and placed in a beaker containing a solution. The results
in the table below. (3 marks)

Feature	Result
Averag ngth of cylinders	56 mm
Stiffne f cylinders	stiff

(a) Account for the results in the table above. (3 marks)

(b) What would be a suitable control set-up for the investigation? (2 marks)

3. The table below shows results of a study of three plants C, D and E growing in different
(1 mark)

Feature	Plant C	Plant D	Plant E
Number of stomata on upper surface of leaf per	4	20	6
Number of stomata on lower surface of leaf per	6	0	8
Thickness of leaf cuticle	0.4	0.1 .	0.2
Surface area of roots (cm"1)	2000	1000	1200

(a) Which one of the plants C, D and E grows in an area of relatively low water availability?
(b) Explain your answer in (i) above.

6.

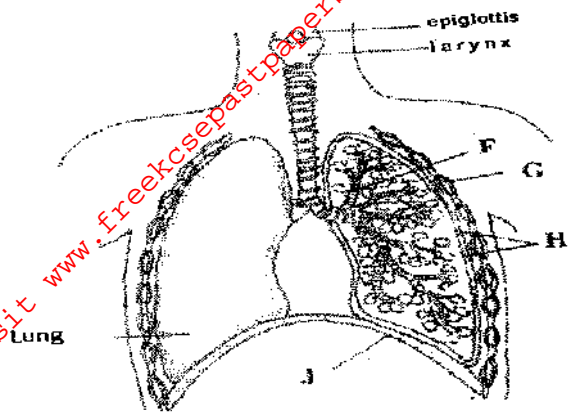

The diagram below represents part of the gaseous exchange system in human.

(2 marks)

For More Free KCSE past papers visit www.freekcsepastpapers.com

For More Free KCSE past papers visit www.freekcsepastpapers.com

(a) Name **the parts** labelled F and G.

F.....

G.....

(b) State one function of each of the parts labelled H and J.

H.....

J.....

For More Free KCSE past papers visit www.freekcsepastpapers.com

7

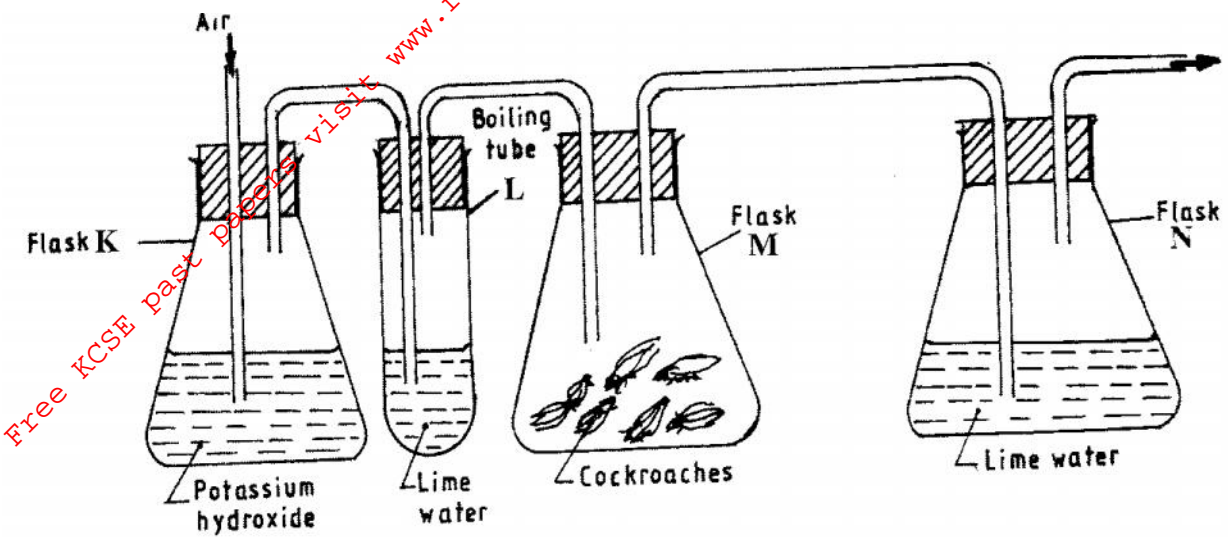

. .The diagram below represents a set-up that students used in an investigation.

a) Name-the physiological process that was being investigated. (1 mark)

(b) State the role of potassium hydroxide in flask K. (1 mark)

(c) Account for the observation in boiling tube L and flask N. (2 marks) L.....
N.....

8. What is the probability of a couple with blood group AB getting a child with blood group AB? Show your working.
(4 marks)

9 State the importance of negative phototaxis to termites. (1 mark)

10 What is meant by the term irritability? (1 mark)

11 (a) State two ways in which heart muscles are special. *(2* marks)

(c) Name the muscles found in the following organs; (2 marks)

For More Free KCSE past papers visit www.freekcsepastpapers.com

stomach;.....,.....,.....,.....
.

bone.....

12 (a) Name the part of a light microscope used to bring an image of a specimen into sharp focus. (I mark)

(b) Why is it recommended to keep the stage of the microscope dry? (1 mark)

13 State **three** factors that affect the rate of diffusion. (3 marks)

14 (a) Name the type of respiration that is most efficient. (1 mark)

(b) Give a reason for your answer in (a) above (1mks)

15. What name is given to a group of hormones that controls the development of secondary sexual characteristics in a human male?
1 mk)

16.

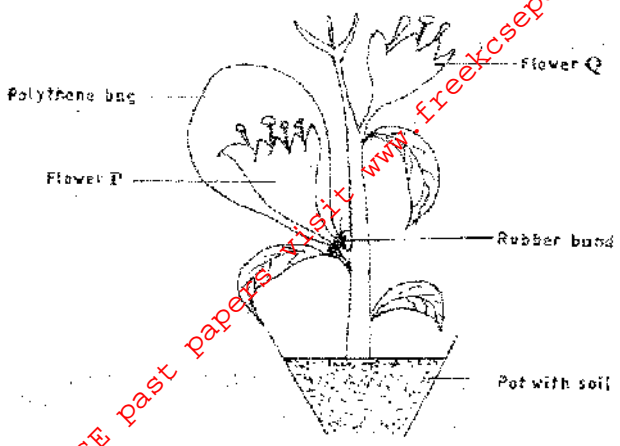

The diagram below represents an experimental set-up used by students to investigate a certain process.

For More Free KCSE past papers visit www.freekcsepastpapers.com

Flower Q produced seeds while P did not. Account for the results.

17. Name two substances that leave the foetal blood through the placenta. (2 marks)

18.Why are plants able to accumulate most of their waste products for long? (1 mark)

19. List **four** symptoms of diabetes mellitus. (4 marks)

20. State **three** aspects that can be used to estimate growth in seedlings. (3 marks)

21. Name the process through which free atmospheric nitrogen is converted into nitrates. (l mark)

22. State the importance of divergent evolution to organisms. (2 marks)

23.Name the strengthening materials found in the following support tissues: (2 marks

(a) collenchyma;.....

(b) xylem.....

24. State four characteristics of apical meristem cells. (4 marks)

For More Free KCSE past papers visit www.freekcsepastpapers.com

25 State the role of the following hormones in the life cycle of insects: (2 marks)

ecdysone hormone; ……„,

juvenile hormone……

26 (a) State the theories of evolution proposed by the following scientists. (2 marks

Darwin……

Jean-Baptiste Lamarck……„.,……

(b) State the evidence of evolution based on Cell

(i)organelles……

……

(ii) fossils……

……

27. What is the function **of** contractile vacuoles in amoeba? (1mark)

28. state two differences between open and closed circulatory systems. (2 marks)

29.Name two nutrients that are absorbed without being digested by enzymes in humans. (2 marks)

30.Name the organelle that is involved in each of the following: (2 marks)

(a) manufacture of lipids ……

(b) formation of lysomes ……

2012 BIOLOGY QUESTIONS