for free papers visit www.freekcsepastpapers.com

Name…….……...Index Number……./..… Cl……. Adm …….

232/2
PHYSICS
Paper 2
(Theory)
March/April 2016
2 hours

Candidate's Signature…..…….

Date…….

MOKASA JOINT EXAMINATIONS
Kenya Certificate of Secondary Education (KCSE)
PHYSICS
Paper 2
(Theory)
2 hours

Instructions to candidates

- *Write your **name** and **index number** in the spaces provided above.*
- *Sign and write the date of examination in the spaces provided above.*
- *This paper consists of **TWO** sections: **A** and **B**.*
- *Answer **ALL** the questions in sections **A** and **B** in the spaces provided.*
- ***ALL** working **MUST** be clearly shown.*
- *Non-programmable silent electronic calculators and KNEC mathematical tables may be used.*
- ***This paper consists of 13 printed pages.***
- ***Candidates should check the question paper to ascertain that all the pages are printed as indicated and that no questions are missing**.*

For Examiner's Use Only

Section	Question	Maximum Score	Candidate's Score
A	1 - 12	25	
B	13	9	
	14	8	
	15	11	
	16	10	
	17	8	
	18	9	
	Total Score	80	

for free papers visit www.freekcsepastpapers.com

Section A (25 marks)

*Answer **ALL** the questions in the spaces provided.*

1.

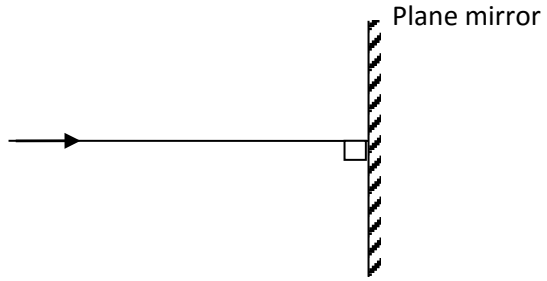

Figure1

Figure 1 show a ray of light incident on a plane mirror.

(a) On the diagram, indicate the direction of the reflected ray. (1mark)

(b) Give reason for the path shown above. (1mark)

2. State what happens to the image when one moves closer to the object when using a pinhole camera. (1mark)

3. An object of height 2 cm is placed 25 cm in front of a concave mirror. A real image is formed 75 cm from the mirror. Calculate the height of the image. (2marks)

4. State the law of magnetism. (1mark)

for free papers visit www.freekcsepastpapers.com

5. State and explain the functions of the keeper when storing magnets. (2marks)

6.

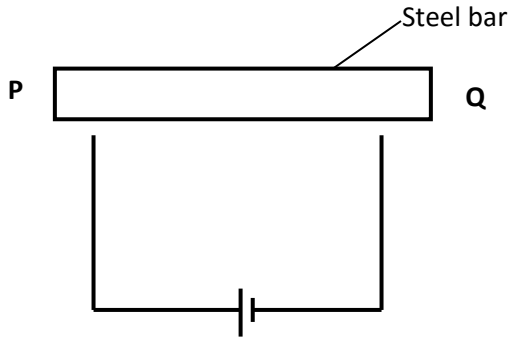

Figure 2

Figure 2 shows a steel bar to be magnetized.

Complete the circuit such that both poles **P** and **Q** acquire opposite polarity (North- south respectively). (1mark)

7.

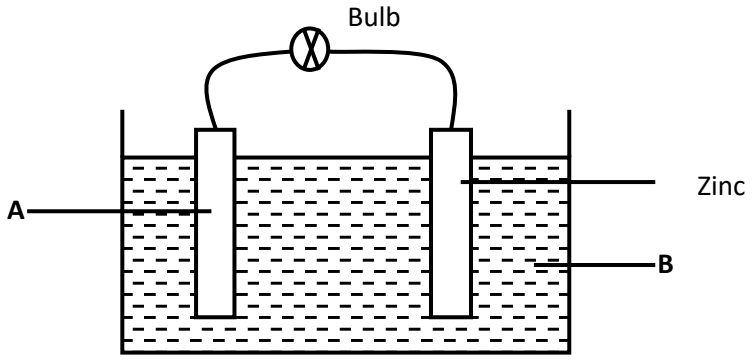

Figure 3

Figure 3 shows a set up of a simple cell.

(a) Name the electrode **A** and electrolyte **B**. (2marks)

A:

B:

(b) State **two** reasons why the bulb goes off a short time. (2marks)

for free papers visit www.freekcsepastpapers.com

(c) Give **one** method of minimizing the defect that occurs in plate **A**. (1mark)

8. The chart below shows part of the electromagnetic spectrum.

A	**B**	Visible light	UV light	**C**

(a) Identify the radiation marked A and C. (1mark)

A:

C:

(b) Give **one** application of the radiation marked **B**. (1mark)

9. The range of audible frequencies varies from 20 Hz to 20 kHz. If the speed of sound is 340 m/s, what is the corresponding range of wavelength? (3marks)

10. Distinguish between transverse waves and longitudinal waves. (1mark)

for free papers visit www.freekcsepastpapers.com

11.

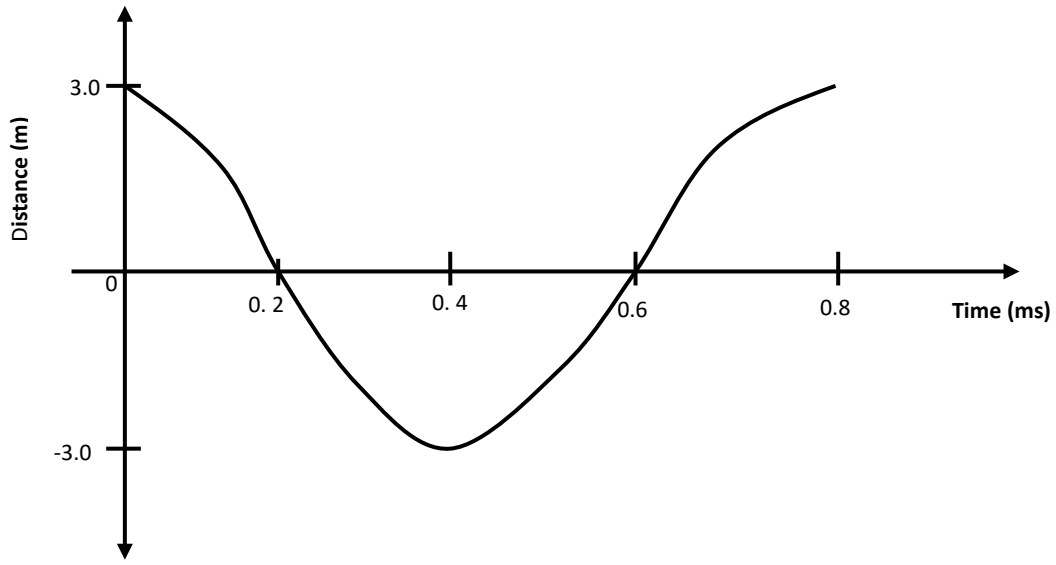

Figure 4

Figure 4 shows a wave form

Determine the wavelength given that the speed of the wave is 400 m/s. (2marks)

12. An electric kettle is rated at 1.8 kW, 240 V. Explain the choice of the safest fuse for the kettle. (the available fuses are 5 A, 10 A, and 20 A) (3marks)

for free papers visit www.freekcsepastpapers.com

Section B (55 marks)

*Answer **ALL** the questions in the spaces provided.*

13.

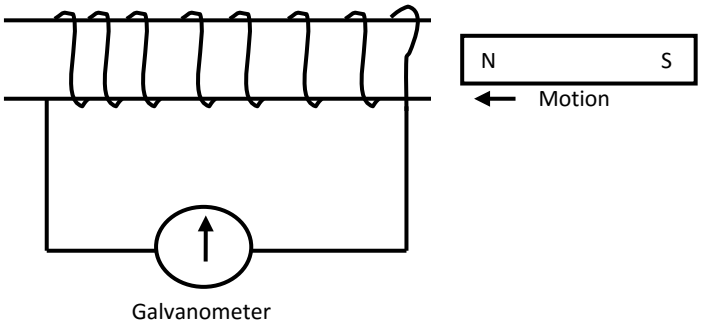

Figure 5

(a) A bar magnet is pushed into a coil as shown in **Figure 5** below.

Explain what happens to the pointer of the galvanometer when the magnet is:

(i) Moved into the coil rapidly? (1mark)

(ii) Remains stationary inside the coil? (1mark)

(b) State **two** ways of increasing the magnitude of induced current in a generator. (2marks)

(c) A transformer has 200 turns in the primary coil and 1000 turns in the secondary coil. The primary coil is connected to an a.c source producing 100 V and rated 500 W. The current delivered by the secondary circuit was found to be 0.95 A.

(i) Determine the efficiency of this transformer. (3marks)

(ii) Explain why the efficiency is less than 100%. (2marks)

for free papers visit www.freekcsepastpapers.com

14. (a) A coin is placed at the bottom of a tall jar. The jar is filled with paraffin to a depth of 32.4 cm and the coin is apparently seen displaced 9.9 cm from the bottom. Determine the refractive index of air with respect to paraffin. (3marks)

(b) Define the term **critical angle**. (1mark)

(c)

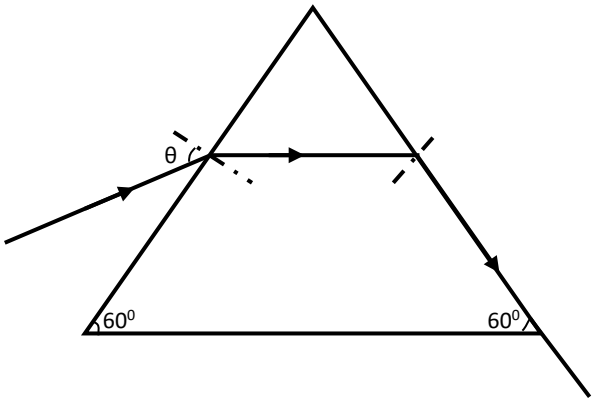

Figure 6

Figure 6 shows a ray of light passing through a glass prism.

If the speed of light in prism is 2.0×10^8m/s

(i) Determine the refractive index of the prism material given that the speed of light in air is 3.0×10^8m/s. (2marks)

(ii) Determine the value of the critical angle c and show it on **Figure 6**. (2marks)

for free papers visit www.freekcsepastpapers.com

15. (a) Differentiate between an Ohmic and non-ohmic conductor giving **one** example in each case. (2marks)

(b)

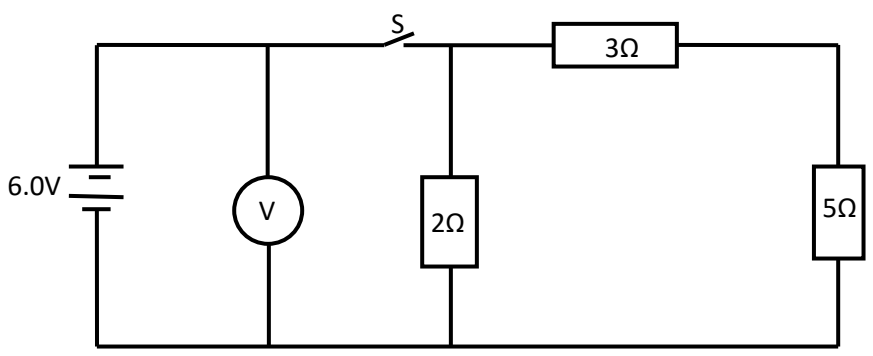

Figure 7

Figure 7 shows a circuit with resistors and voltmeter connected to a battery.

(i) If each cell has an internal resistance of 0.7Ω, determine the total resistance in the circuit. (3marks)

(ii) What amount of current flows through the 3Ω resistor when the switch is closed? (3marks)

(iii) What is the reading of the voltmeter when the switch S is

(I) Open (1mark)

for free papers visit www.freekcsepastpapers.com

(II) Closed (1mark)

(iv) Account for the difference between the answers in (I) and (II) above. (1mark)

16.

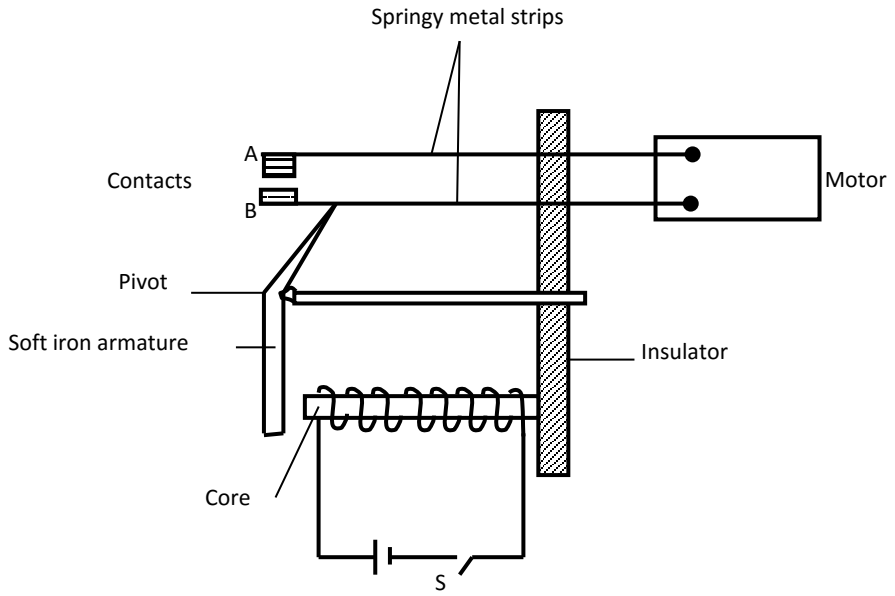

Figure 8

Figure 8 shows an electromagnetic relay being used to switch an electric motor on and off. The electromagnet consists of a coil of wire wrapped around a core. The motor in figure is switched off.

(a) Suggest suitable material for the core. (1mark)

(b) What happens to the core when switch S is closed? (2marks)

(c) Why do the contacts A and B close when the switch S is closed. (2marks)

(d) When the switch S is opened, what will happen to;

(i) The core (1mark)

for free papers visit www.freekcsepastpapers.com

(ii) Soft iron armature. (1mark)

(e) Give **one** other application of an electromagnet. (1mark)

(f) State **two** ways in which an electromagnet could be made more powerful. (2marks)

17.

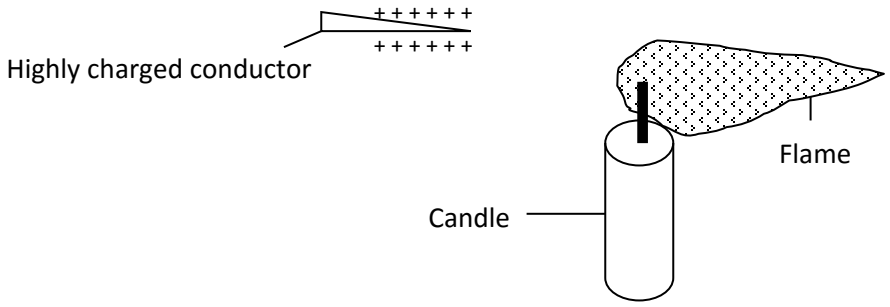

Figure 9

(a) Give a reason why a candle flame is blown when a highly charged conductor is brought close to it as shown in **Figure 9**. (2marks)

for free papers visit www.freekcsepastpapers.com

(b)

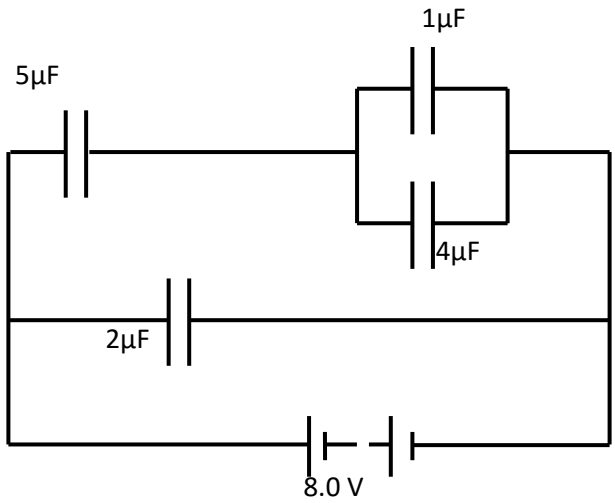

Figure 10

Figure10 shows 1μF, 2μF, 4μF and 5μF capacitors connected to a battery.

Determine:

(i) The total capacitance. (2marks)

(ii) The total charge. (2marks)

(iii) Voltage across the 4μF capacitor. (2marks)

for free papers visit www.freekcsepastpapers.com

18.

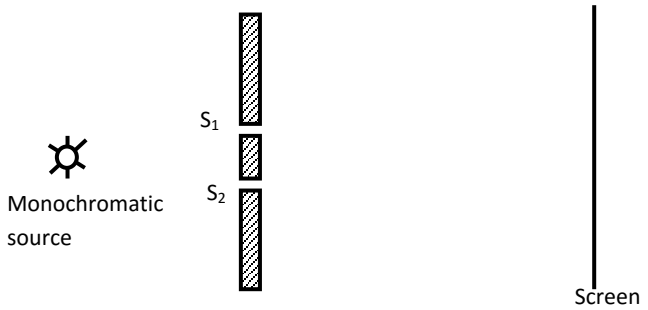

Figure 11

(a) In an experiment to observe interference of light a double slit experiment was placed close to the monochromatic source as shown in **Figure 11**.

(i) State the function of the double slit. (1mark)

(ii) Describe what is observed on the screen. (2marks)

(b) **Figure 12** shows an object O placed in front of a diverging lens whose principal focus is F.

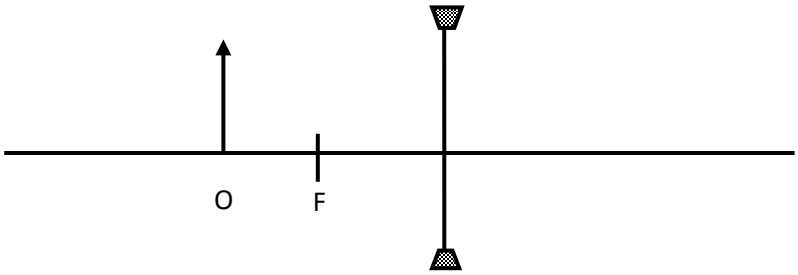

Figure 12

On the diagram, draw rays diagram to locate the image formed. (3marks)

for free papers visit www.freekcsepastpapers.com

(c)

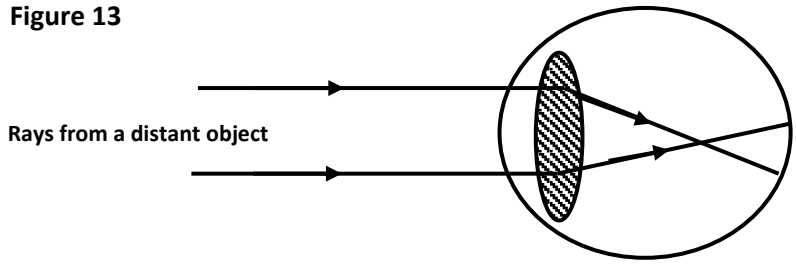

Figure 13

Figure 13 shows a defective eye focusing a distant object.

(i) Name the defect. (1mark)

(ii) On the same diagram, sketch the appropriate lens to correct the defect and sketch the rays to show the effect of the lens. (2marks)