**Name: ……. Adm. No …….**

# GEOGRAPHY TERM III
# TIME : 2 HOURS

**INSTRUCTIONS TO CANDIDATES**

(a) Write your Name, Admission Number and Class in the space provided above.
(b) Answer all the questions in the spaces provided.

for free papers visit: www.freekcsepastpapers.com

## ANSWER ALL QUESTIONS ON SPACE PROVIDED

**1.** (a) State four reasons why its important to study geography (4mks)

(b) Mention branches of geography (2mks)

2. (a) Describe the solar system (2mks)

(b) State the characteristics of the sun (3mks)

(c) The local time at station x $60^0$w is 11.30a.m what is the time at station Y $37^0$E (2mks)

for free papers visit: www.freekcsepastpapers.com

(d) With aid of well labeled diagram describe the occurrence of solar eclipse (6mks)

3. (a) Name the layers of the atmosphere (4mks)

(b) State the characteristics of the troposphere (3mks)

for free papers visit: www.freekcsepastpapers.com

4. (a) Name three forms of precipitation that commonly occur in Kenya (3mks)

(b) What's Stevenson's Screen (2mks)

(c) Mention instruments found in the stevenson's screen (2mks)

for free papers visit: www.freekcsepastpapers.com

5. (a) Apart from water vapour, name other three substances that are suspended in the atmosphere (3mks)

(b) Give two factors that are considered when classifying clouds (2mks)

(c) State four proofs that the earth is Spherical (4mks)

6. (a) Define statistics (2mks)

(b) State four methods used to collect statistical data (4mks)

7. (a) Name types of field work (2mks)

(b) Why is it necessary to carry a pre-visit in field work (4mks)

for free papers visit: www.freekcsepastpapers.com

8. (a) Define earth movement (2mks)

(b) Identify two causes of earth movement (2mks)

(c) Name fold mountains found in the following countries (3mks)

Asici

North America

South America

for free papers visit: www.freekcsepastpapers.com

(d) Other than Fold Mountains name other result and features of folding (2mks)

(c) Through aid of diagrams explain how the rift valley was formed through tensional forces (5mks)

9. (a) Define climate (2mks)

(b) State factors influencing climate of a place (4mks)

(c)

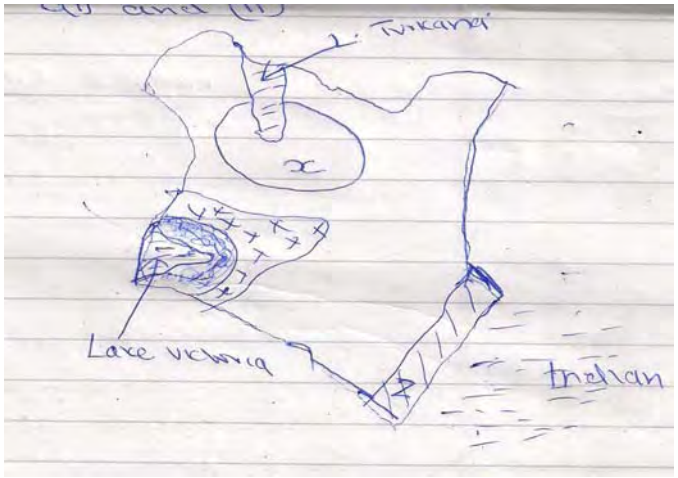

The Map below shows climate regions of Kenya . use it to answer questions below c(i) and (ii)

for free papers visit: www.freekcsepastpapers.com

(c) (i) Name the climatic regions marked x and y (2mks)

(ii) State four characteristics of the climatic region marked 2 (4mks)

10. (a) What is a mineral (2mks)

(b) Describe the following characteristics of minerals

(i) Lustre (2mks)

(ii) Colour (2mks)

(c) Name two examples of extrusive igneous (2mks)

for free papers visit: www.freekcsepastpapers.com

11. (a) Differentiate between Magma and Lava (2mks)

(b) Name intrusive features of volcanicity (3mks)

(c) Explain three ways in which volcanic features influence human activities (6mks)

for free papers visit: www.freekcsepastpapers.com